Shade a Percentage of Blocks

Name: _____ Score: _____

Shade a percentage of the blocks in each figure.

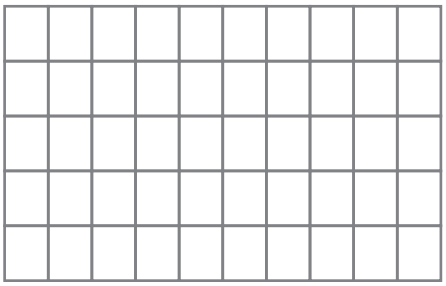

Shade 20 %

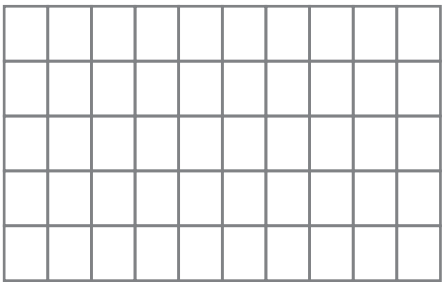

Shade 16 %

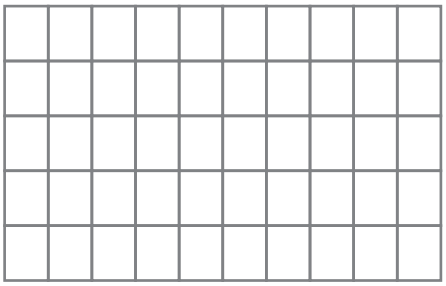

Shade 40 %

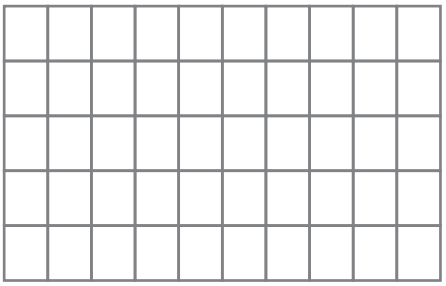

Shade 28 %

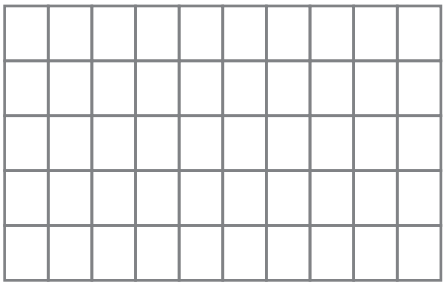

Shade 98 %

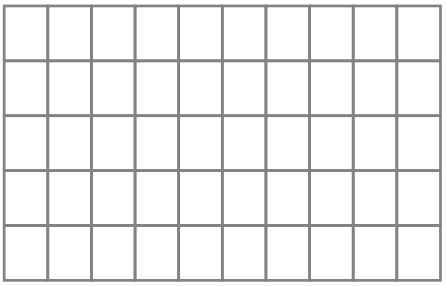

Shade 24 %

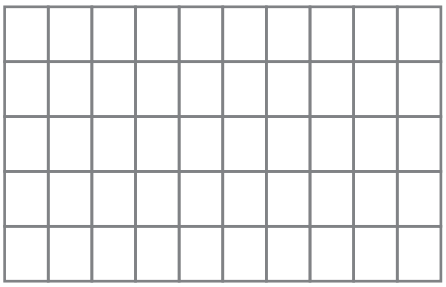

Shade 68 %

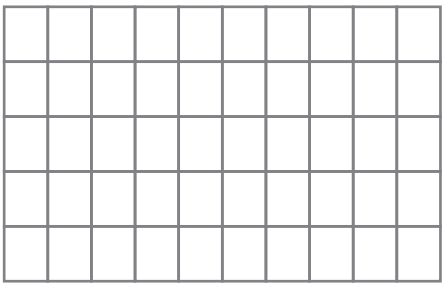

Shade 32 %

copyright: www.mathinenglish.com

Answers

N.B. A lot of different combinations are possible.

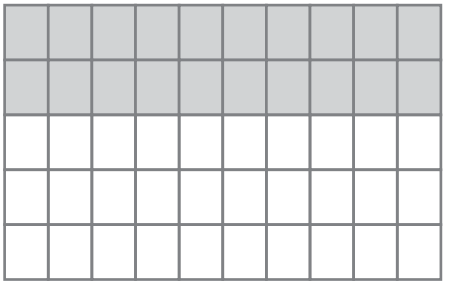

20 % = 10 blocks

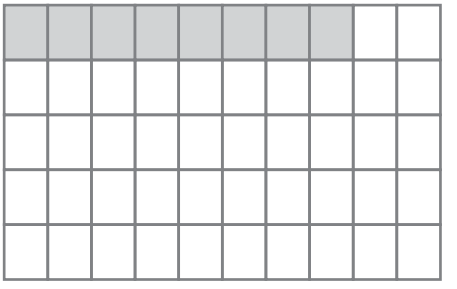

16 % = 8 blocks

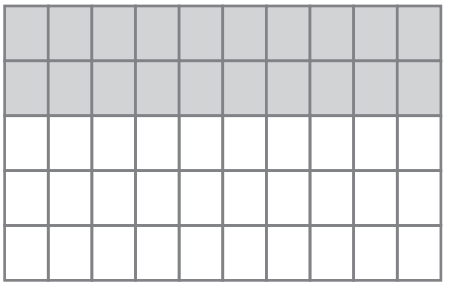

40 % = 20 blocks

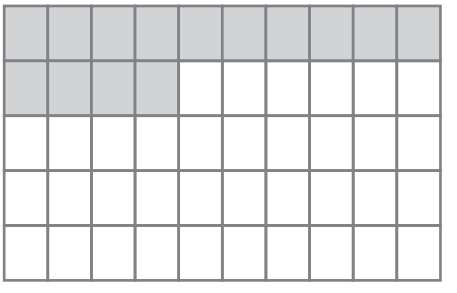

28 % = 14 blocks

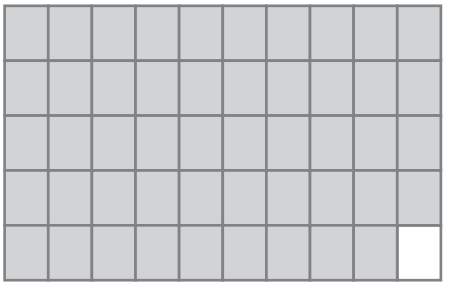

98 % = 49 blocks

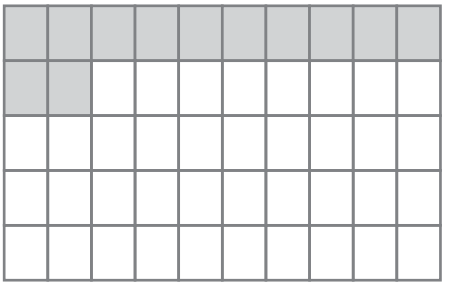

24 %= 12 blocks

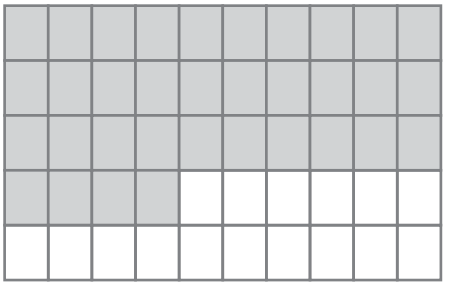

68 % = 34 blocks

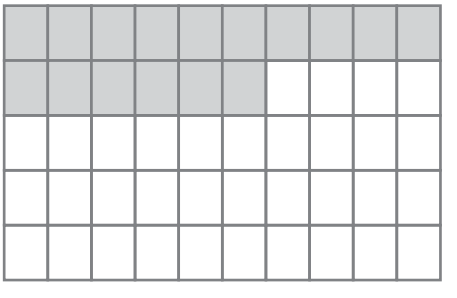

32 % = 16 blocks

copyright: www.mathinenglish.com