Shade a Percentage of Blocks

Name: _____ Score: _____

Shade a percentage of the blocks in each figure.

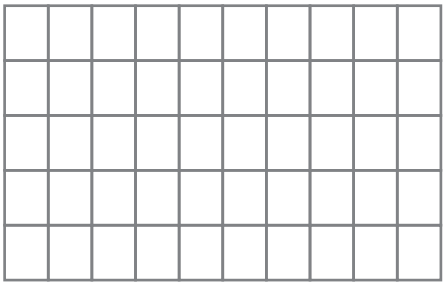

Shade 10 %

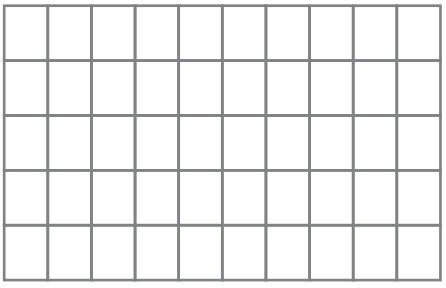

Shade 12 %

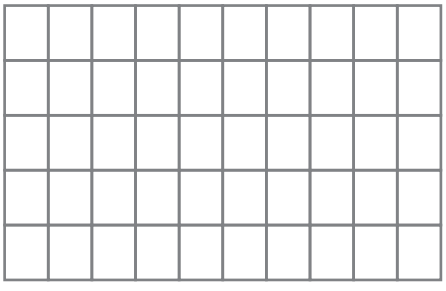

Shade 50 %

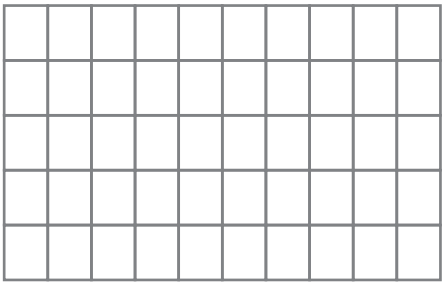

Shade 22 %

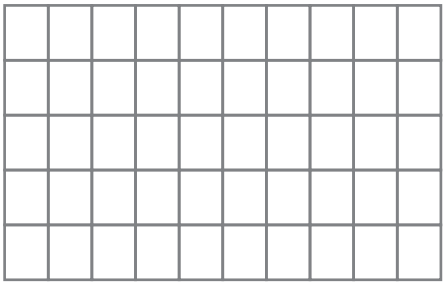

Shade 84 %

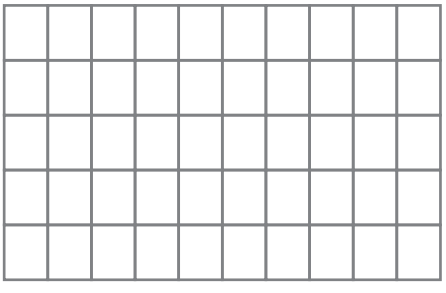

Shade 38 %

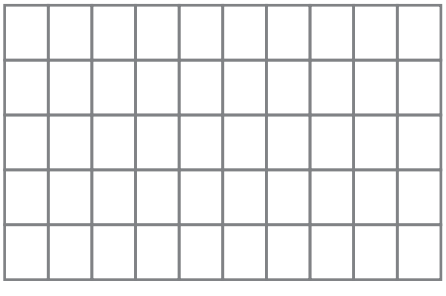

Shade 62 %

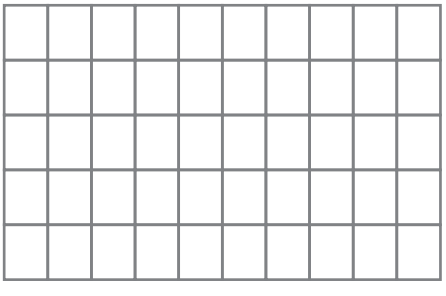

Shade 72 %

copyright: www.mathinenglish.com

Answers

N.B. A lot of different combinations are possible.

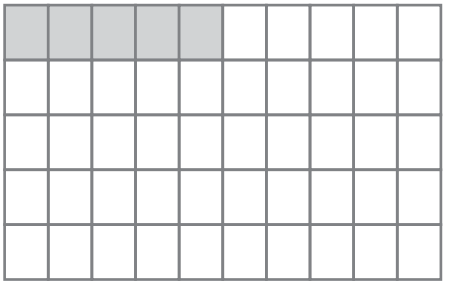

10 % = 5 blocks

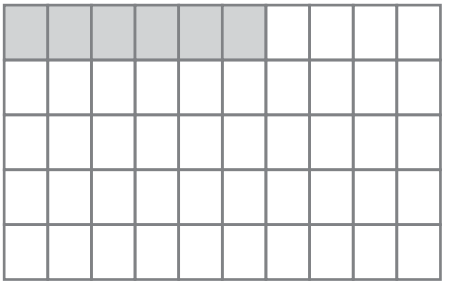

12 % = 6 blocks

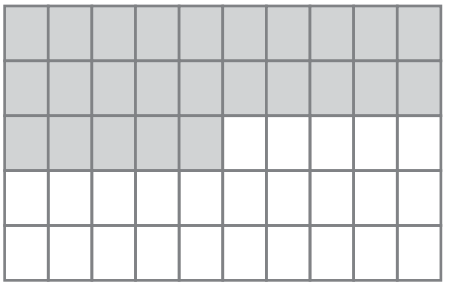

50 % = 25 blocks

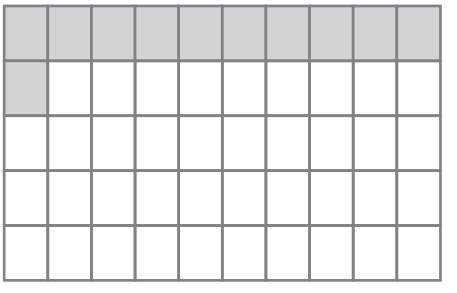

22 % = 11 blocks

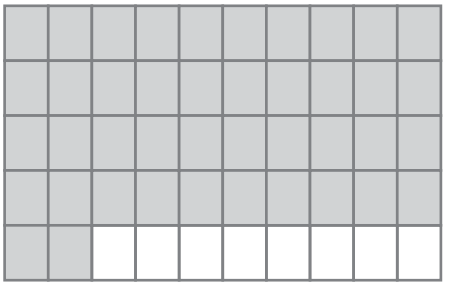

84 % = 42 blocks

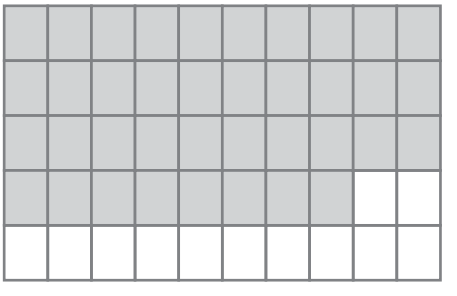

38 % = 19 blocks

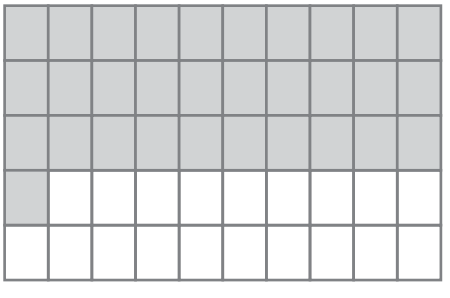

62 % = 31 blocks

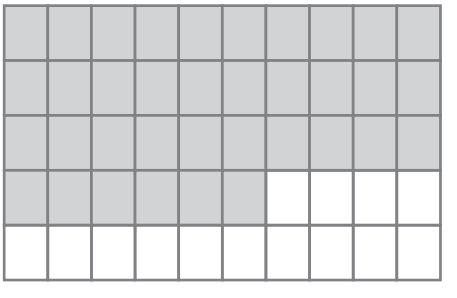

72 % = 36 blocks

copyright: www.mathinenglish.com