Shading Percentages

Name: _____ Score: _____

Shade a percentage of the blocks in each figure.

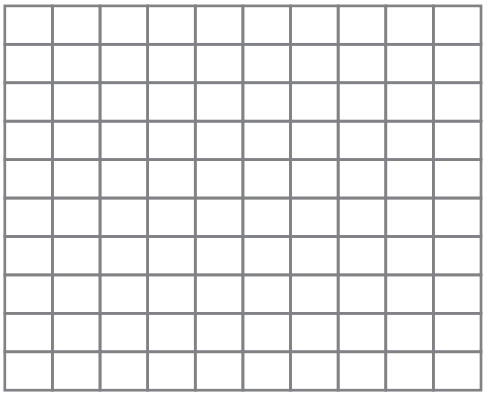

Shade 25 %

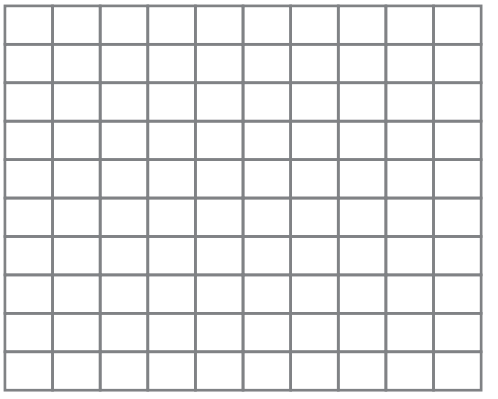

Shade 67 %

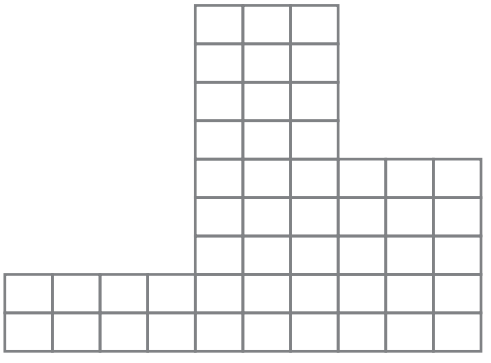

Shade 20 %

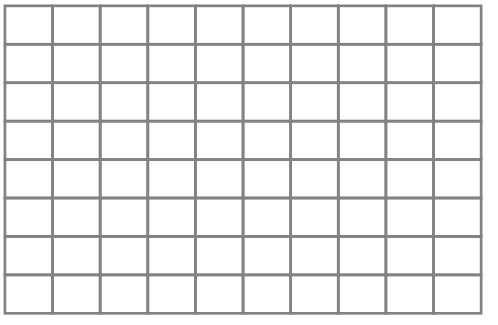

Shade 80 %

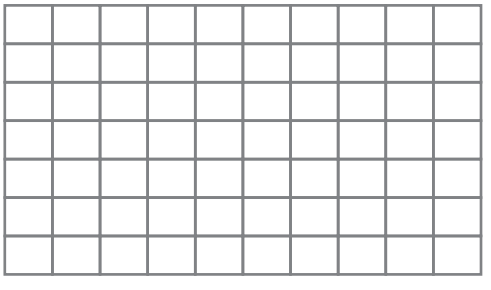

Shade 40 %

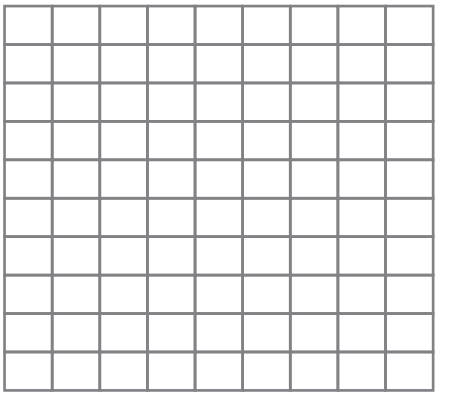

Shade 60 %

copyright: www.mathinenglish.com

Answers

Shade a percentage of the blocks in each figure.

N.B. A lot of different combinations are possible.

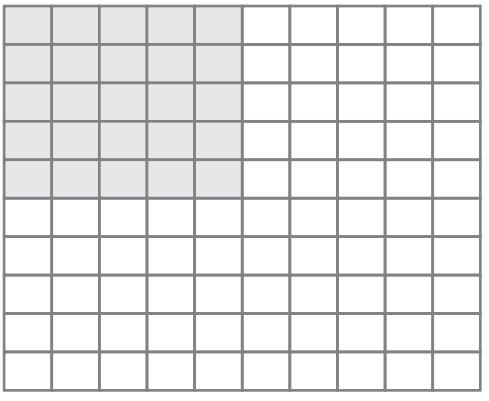

Shade 25 % = 25 blocks

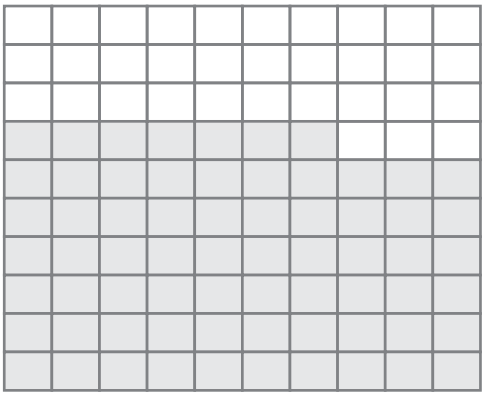

Shade 67 % = 67 blocks

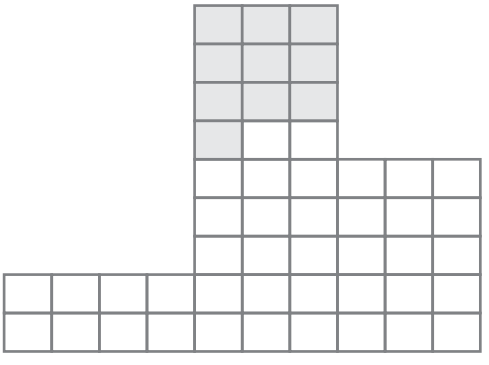

Shade 20 % = 10 blocks

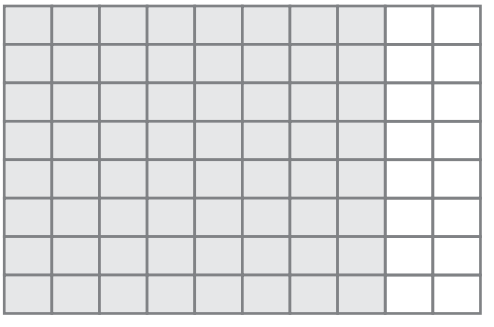

Shade 80 % = 64 blocks

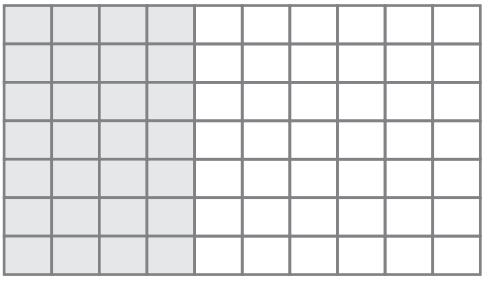

Shade 40 % = 28 blocks

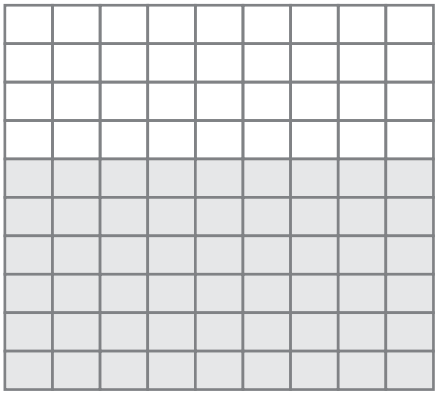

Shade 60 % = 54 blocks

copyright: www.mathinenglish.com