Transform 2D into 3D

Name: _____ Class: _____

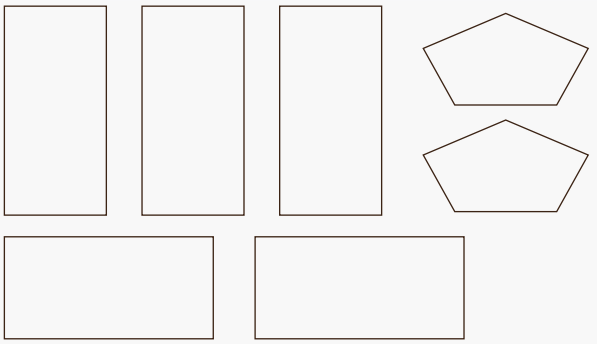

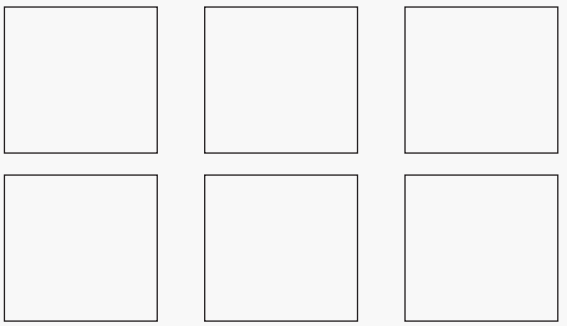

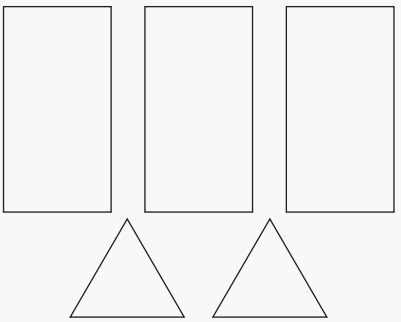

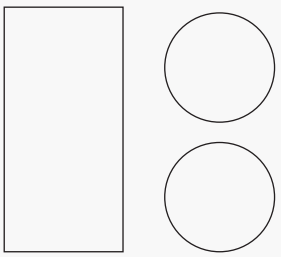

In each set use all the 2D net elements to draw its corresponding 3D shape.

copyright: www.mathinenglish.com

Answers

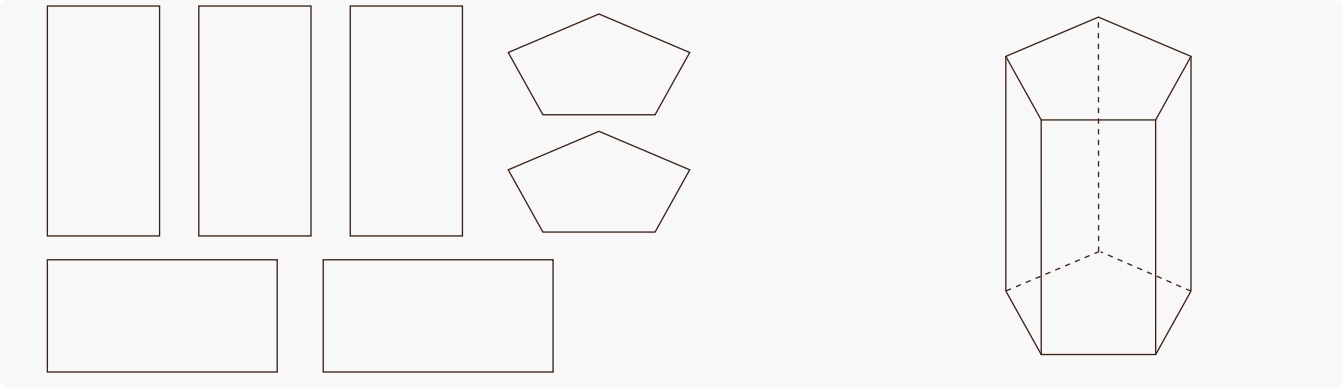

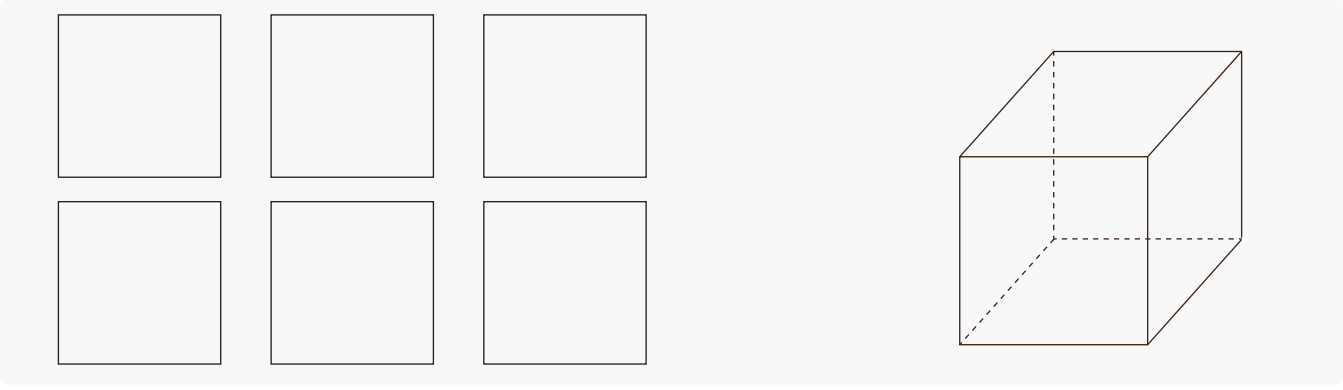

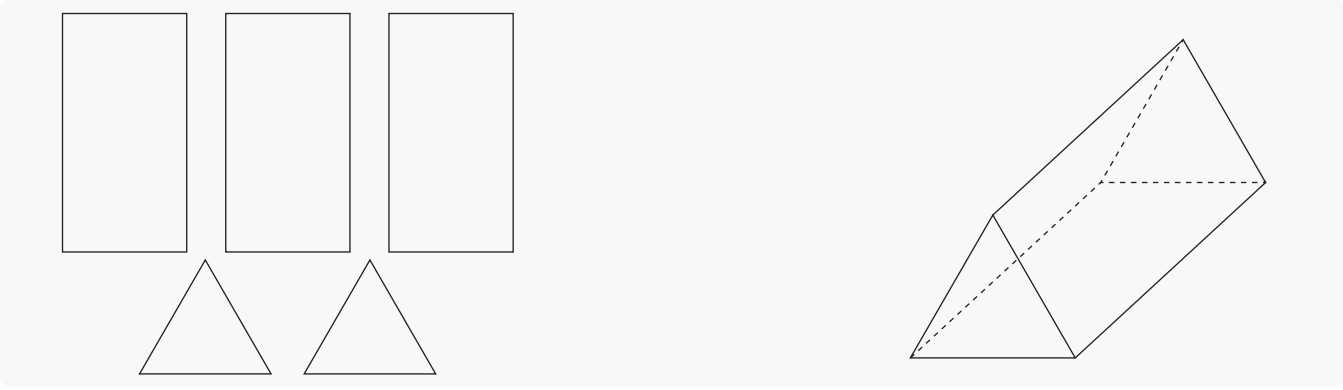

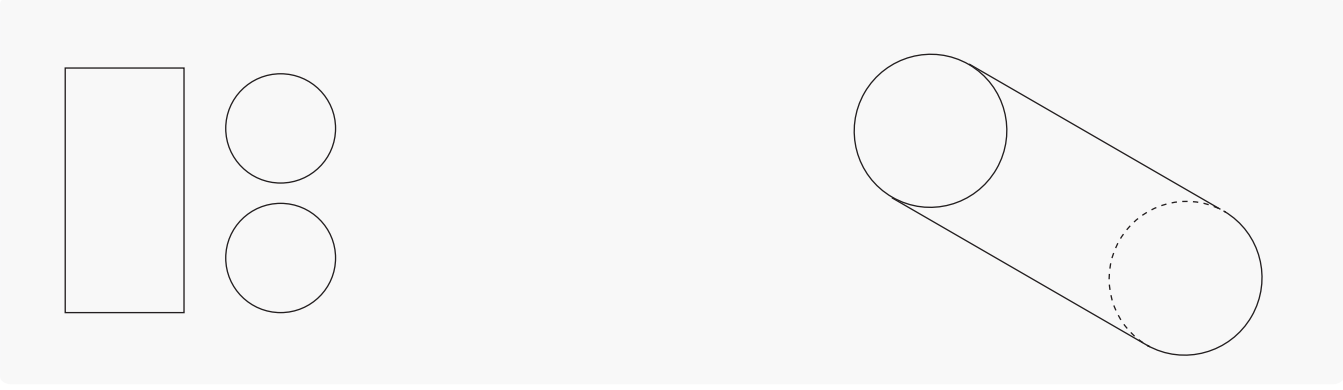

In each set use all the 2D net elements to draw its corresponding 3D shape.

copyright: www.mathinenglish.com