puzzle 1

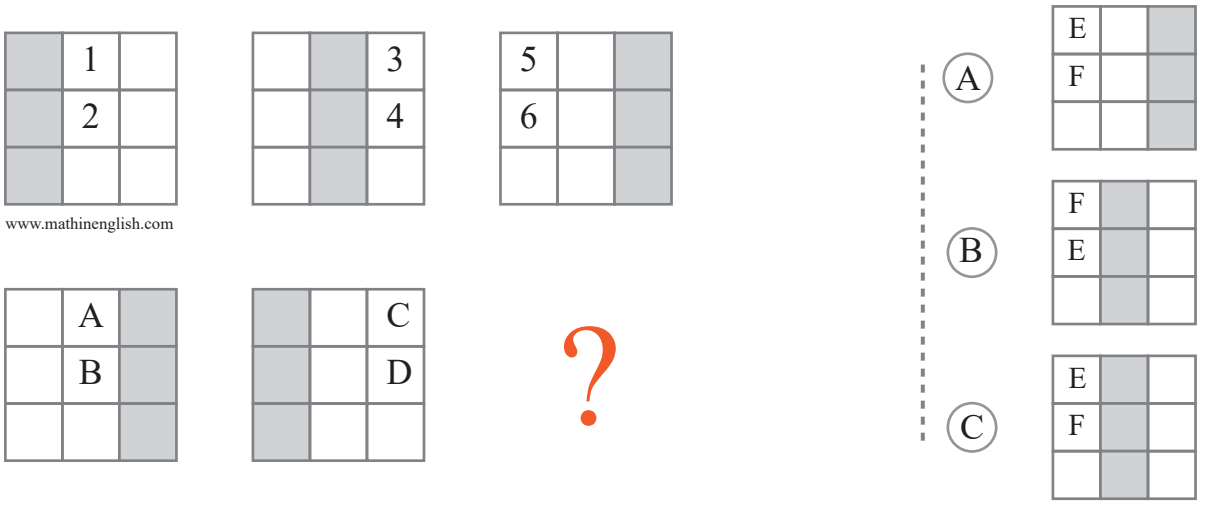

Which option completes this pattern ?

www.mathinenglish.com

puzzle 2

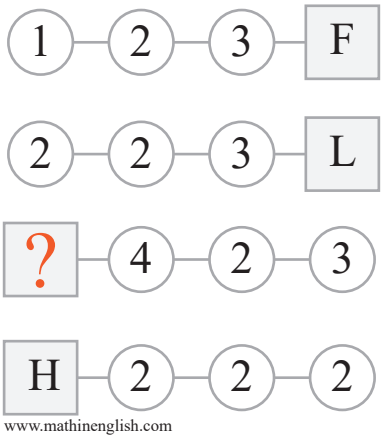

What is the missing letter in this puzzle ?

www.mathinenglish.com

puzzle 3

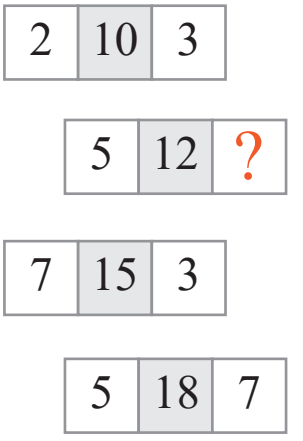

Which number completes the pattern ?

www.mathinenglish.com

puzzle 4

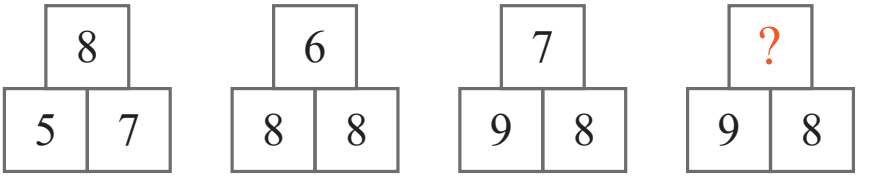

Which number completes this brain teaser ?

www.mathinenglish.com

copyright: www.mathinenglish.com

Answer to brain teasers

puzzle 1 : C
The shaded columns and numbers move 1 step horizontally in each next square with the numbers and letters increasing in value and alternating position.

puzzle 2 : X
Multiply the 3 circles to get the letter value in each row.

puzzle 3 : 3
Each row of blocks follows a +5 pattern starting with a sum of 15 in the first row.

puzzle 4 : 9
The sums of the 3 numbers in each pyramid follow a +2 pattern, starting with 20.

copyright: www.mathinenglish.com