puzzle 1

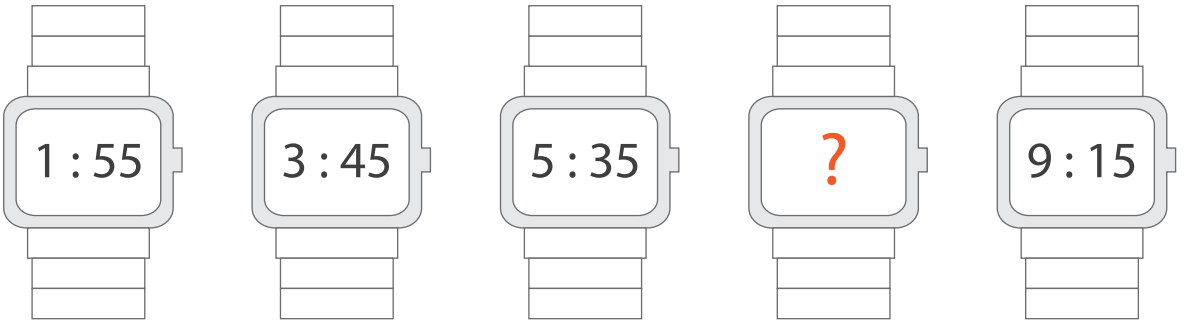

What is the missing time in this pattern ?

www.mathinenglish.com

puzzle 2

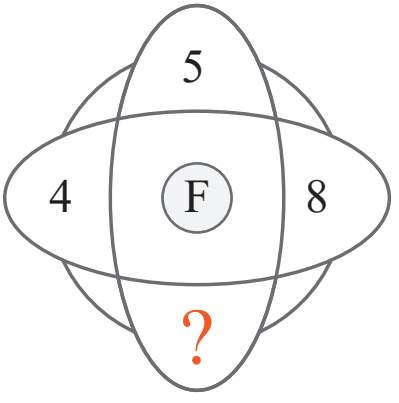

What is the missing number in this puzzle ?

www.mathinenglish.com

puzzle 3

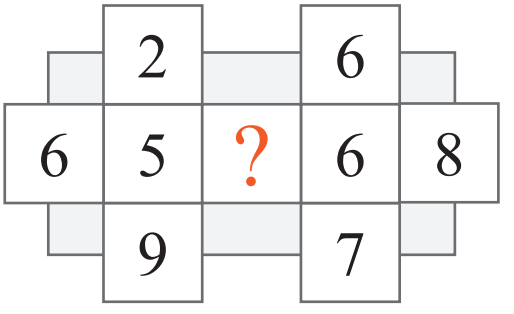

Which number completes the pattern ?

www.mathinenglish.com

puzzle 4

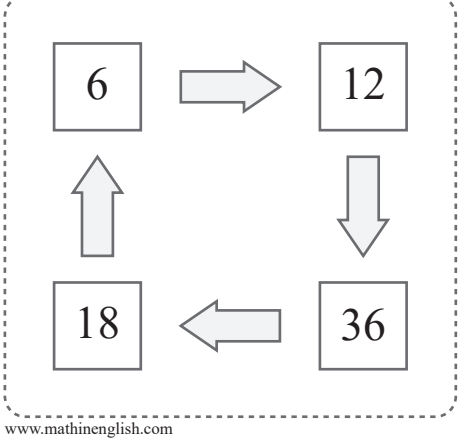

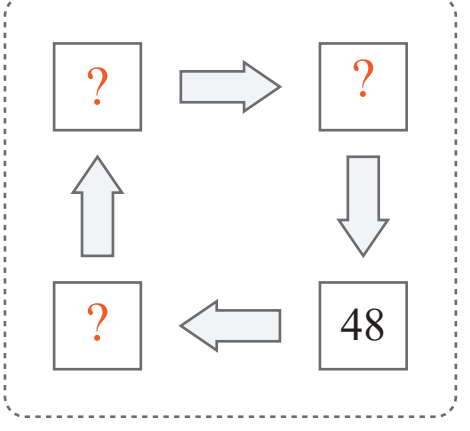

Which 3 numbers are missing here ?

www.mathinenglish.com

copyright: www.mathinenglish.com

Answer to brain teasers

puzzle 1 : 7:25
The time increases by 1:50 in each next watch.

puzzle 2 : 7
The value of F in the center is the average of the opposite numbers.

puzzle 3 : 3
The center number in each cross is the average of its adjacent numbers.

puzzle 4 : 8, 16 and 24
The sequence follows a x 2 x 3 ÷2 ÷ 3 pattern.

copyright: www.mathinenglish.com