Shape Algebra Boxes

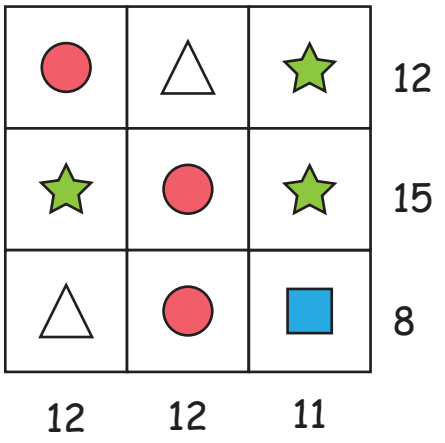

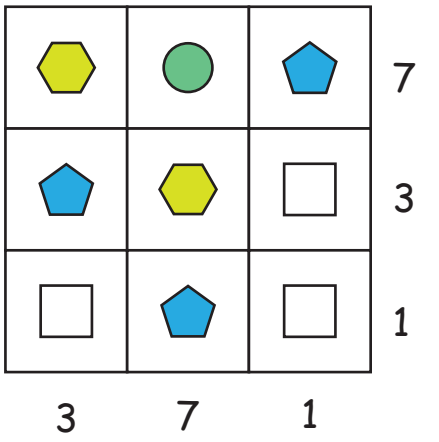

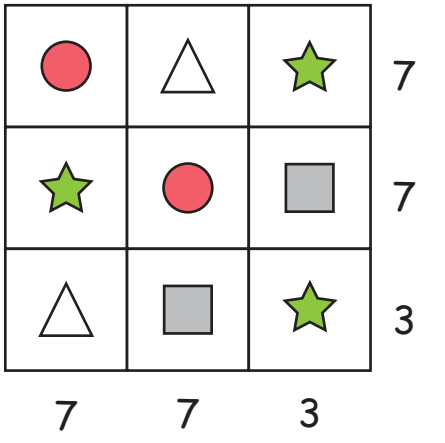

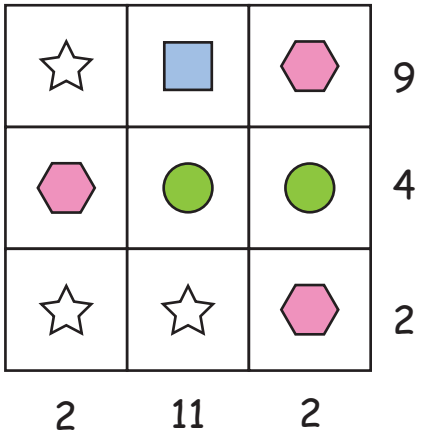

Given the sums of each row and column, find the value of the shapes.

copyright: www.mathinenglish.com

Answers

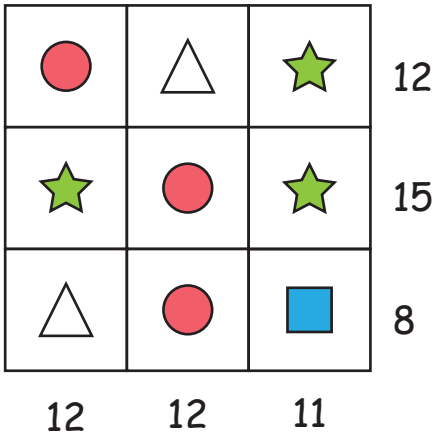

Given the sums of each row and column, find the value of the shapes.

= 5 = 1

= 2 = 5

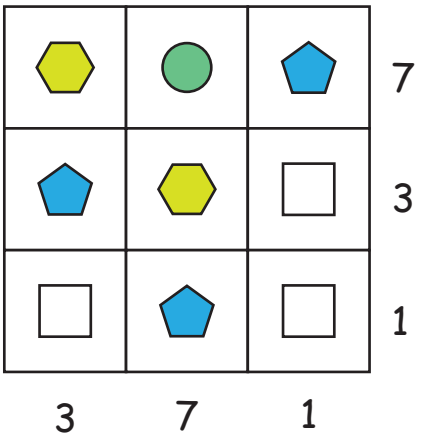

= 0 = 4

= 1 = 2

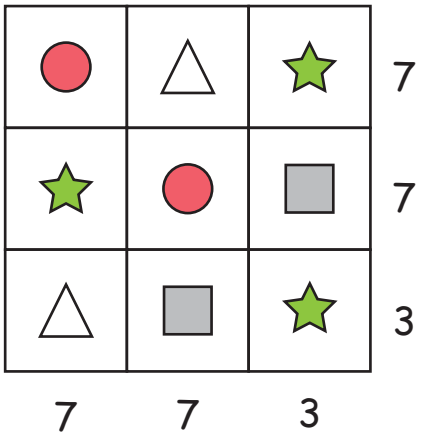

= 5 = 1

= 1 = 1

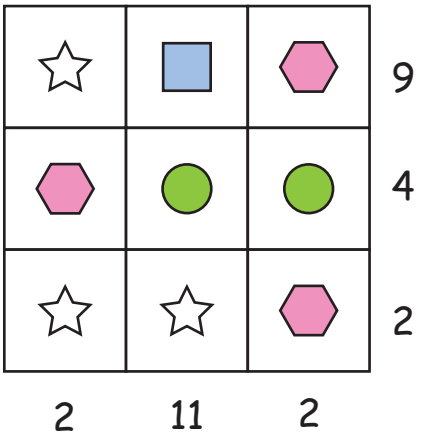

= 0 = 2

= 1 = 8

copyright: www.mathinenglish.com