Shape Algebra Boxes

Given the sums of each row and column, find the value of the shapes.

●	△	△	★	16
★	●	●	●	14
△	●	★	△	16
★	★	★	★	20
17	15	17	17	

★ = ▭ △ = ▭

● = ▭

●	●	□	□	22
★	★	□	□	14
□	□	□	●	19
★	●	□	★	17
17	21	16	18	

□ = ▭ ● = ▭

★ = ▭

○	■	▲	★	14
○	■	○	○	14
○	○	★	■	13
○	★	■	★	12
16	11	14	12	

■ = ▭ ○ = ▭

★ = ▭ ▲ = ▭

⬢	△	⬢	★	17
★	●	⬢	●	16
△	●	⬢	△	29
★	★	⬢	★	6
15	23	12	18	

⬢ = ▭ △ = ▭

★ = ▭ ● = ▭

copyright: www.mathinenglish.com

Answers

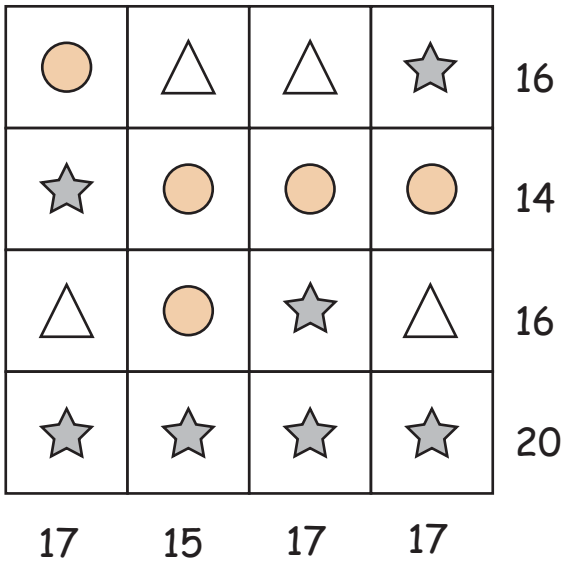

Given the sums of each row and column, find the value of the shapes.

= 5 = 4

= 3

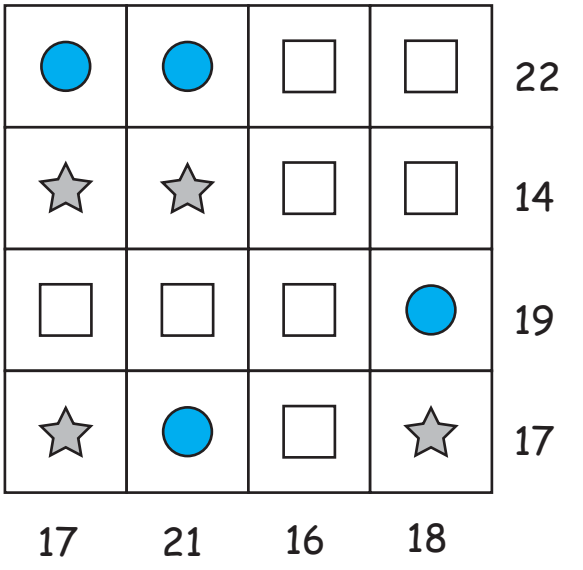

= 4 = 7

= 3

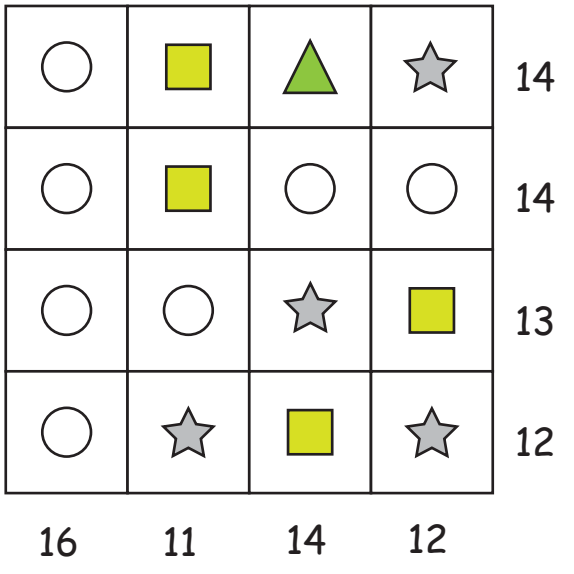

= 2 = 4

= 3 = 5

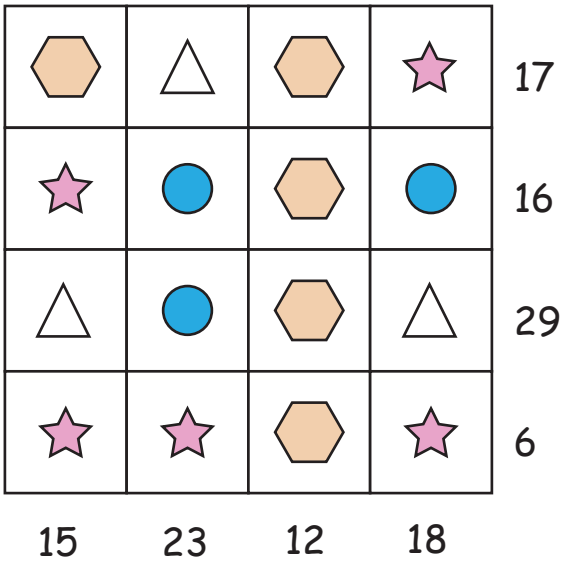

= 3 = 10

= 1 = 6

copyright: www.mathinenglish.com