Shape Algebra Boxes

Given the sums of each row and column, find the value of the shapes.

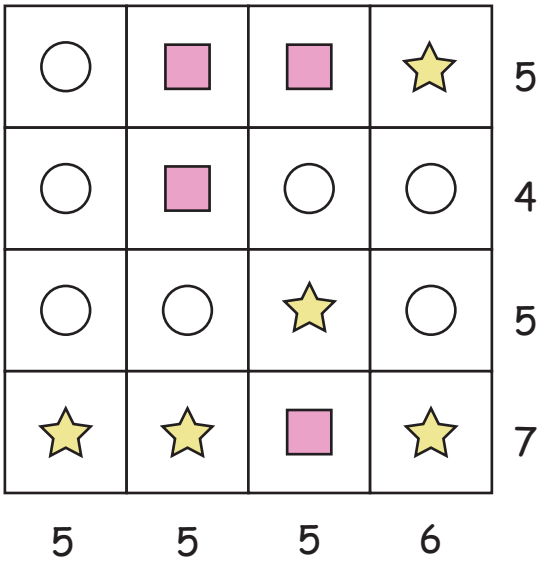

= = =

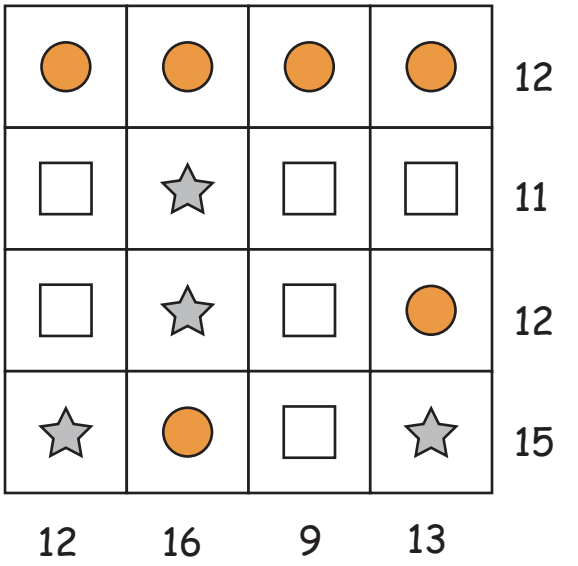

= = =

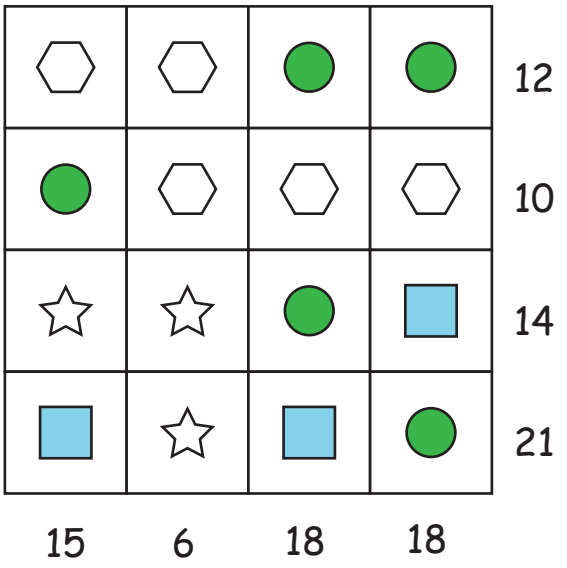

= = = =

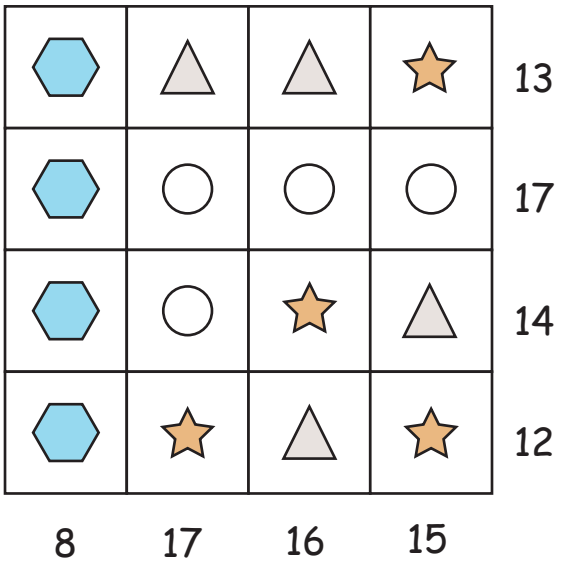

= = = =

copyright: www.mathinenglish.com

Answers

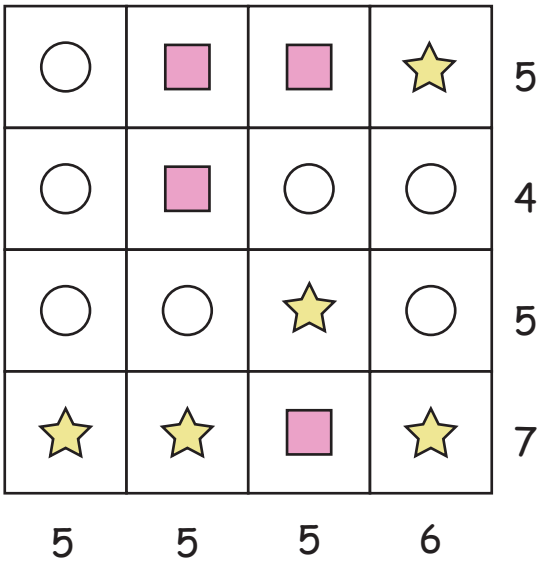

Given the sums of each row and column, find the value of the shapes.

= 1 = 1

= 2

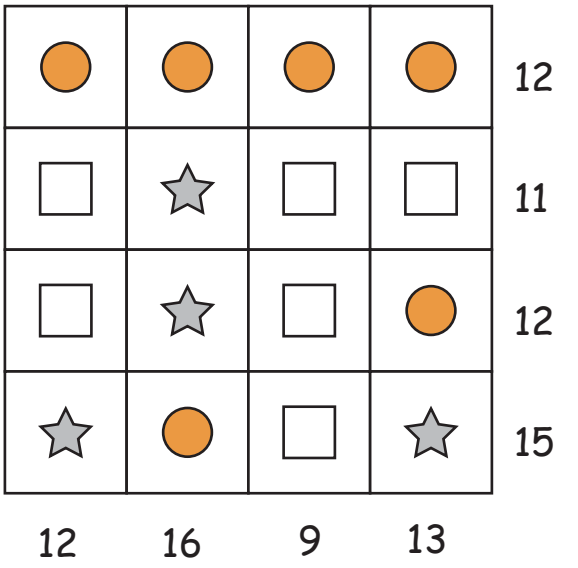

= 2 = 3

= 5

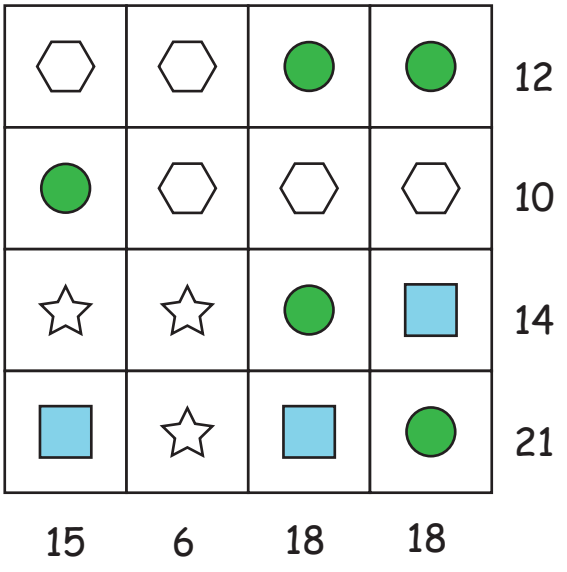

= 1 = 2

= 4 = 8

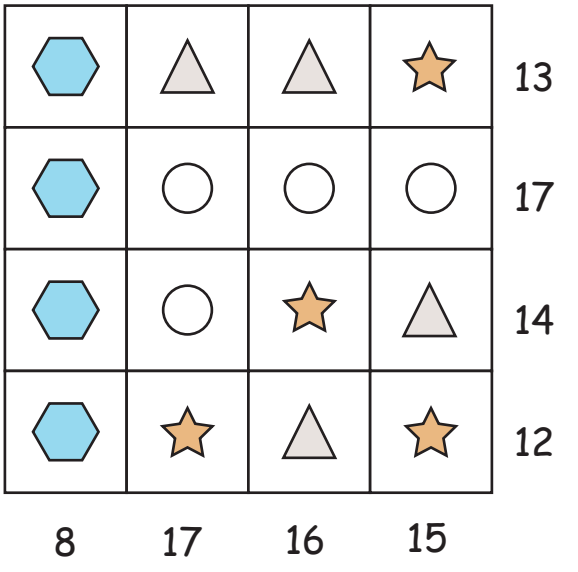

= 2 = 5

= 4 = 3

copyright: www.mathinenglish.com