Shape Algebra Boxes

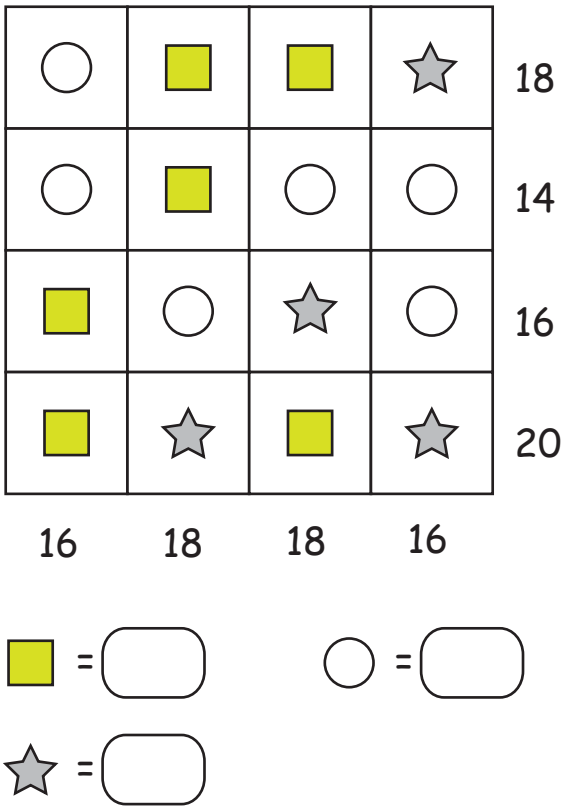

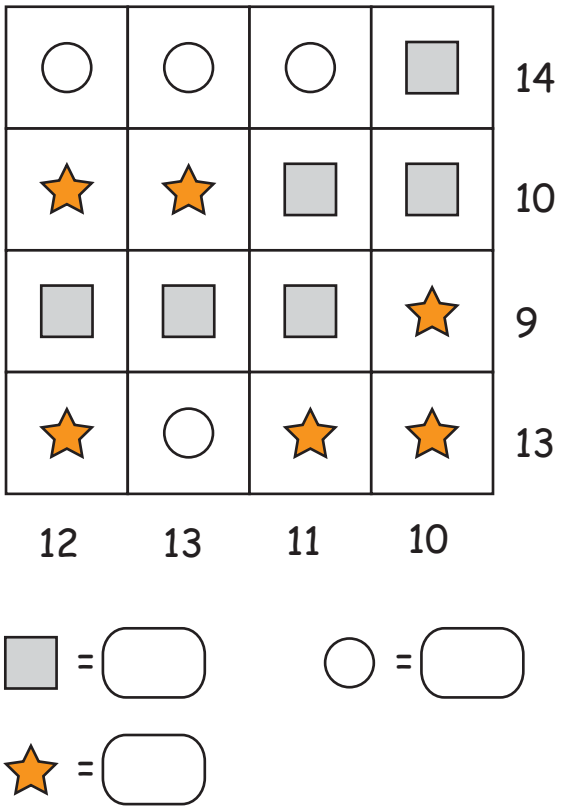

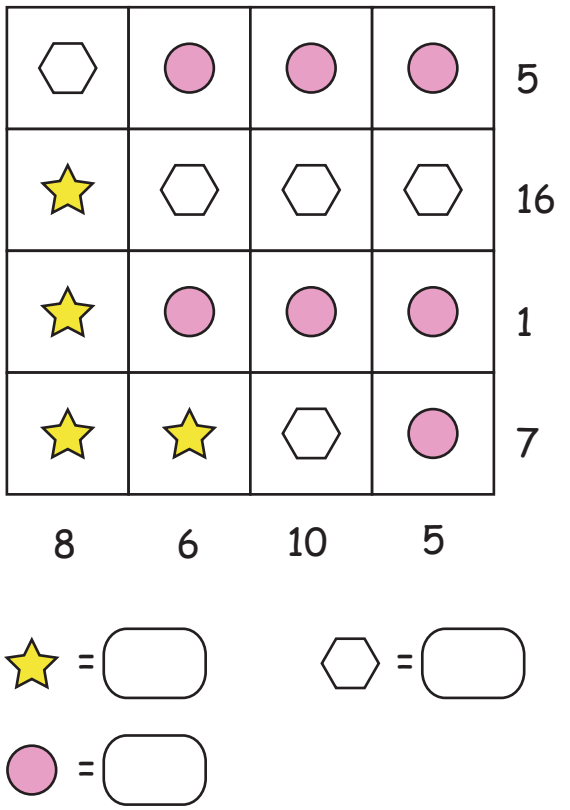

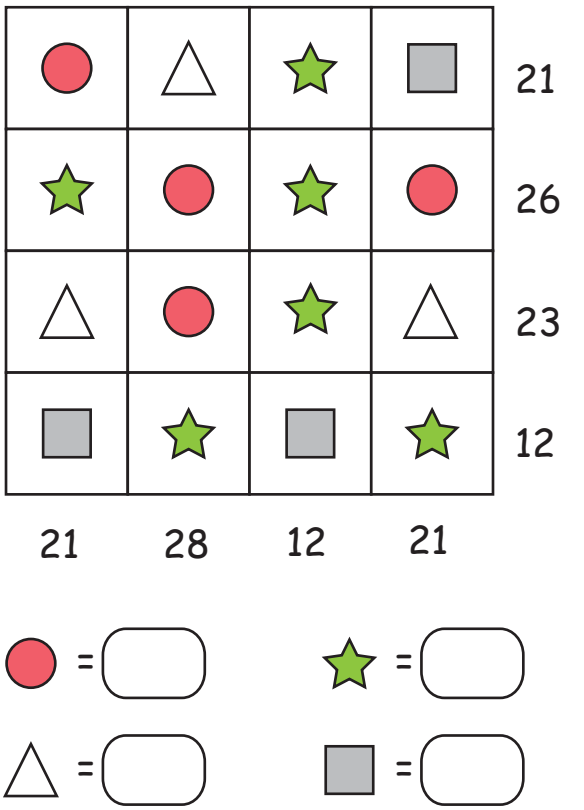

Given the sums of each row and column, find the value of the shapes.

copyright: www.mathinenglish.com

Answers

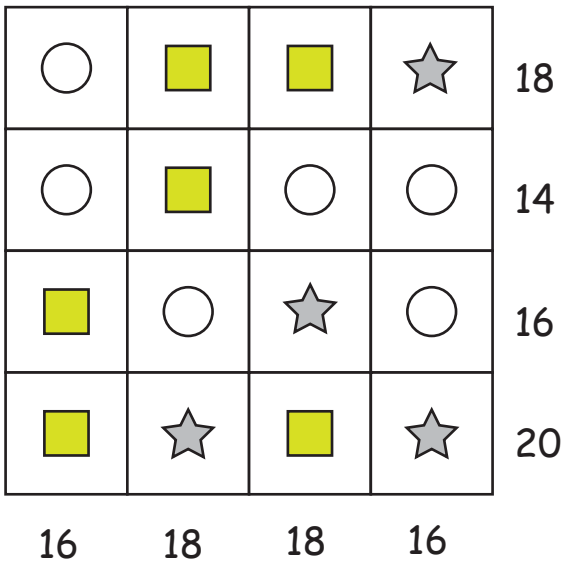

Given the sums of each row and column, find the value of the shapes.

= 5 = 3

= 5

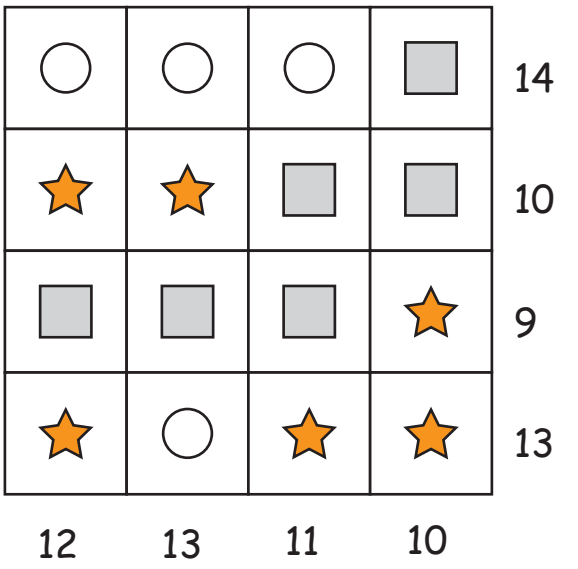

= 2 = 4

= 3

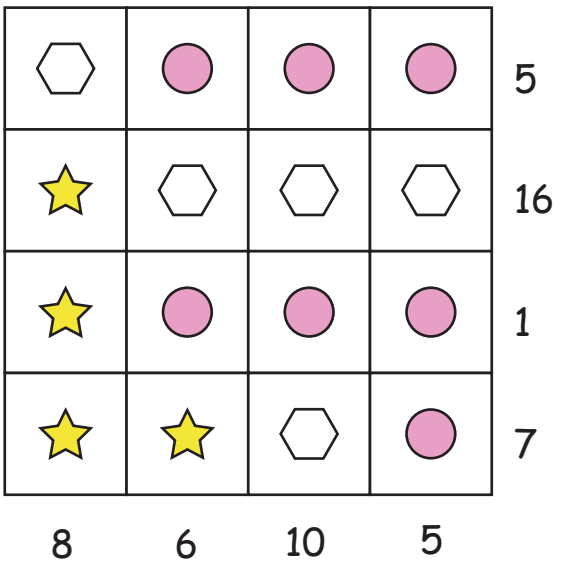

= 1 = 5

= 0

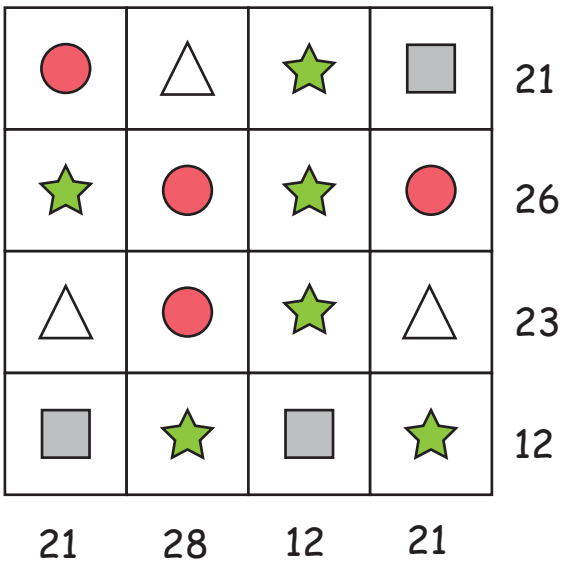

= 10 = 3

= 5 = 3

copyright: www.mathinenglish.com