Shape Algebra Boxes

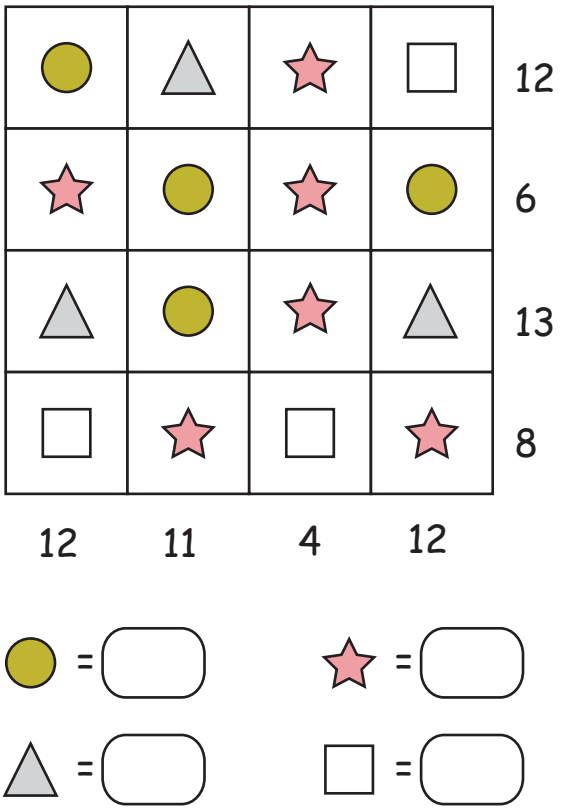

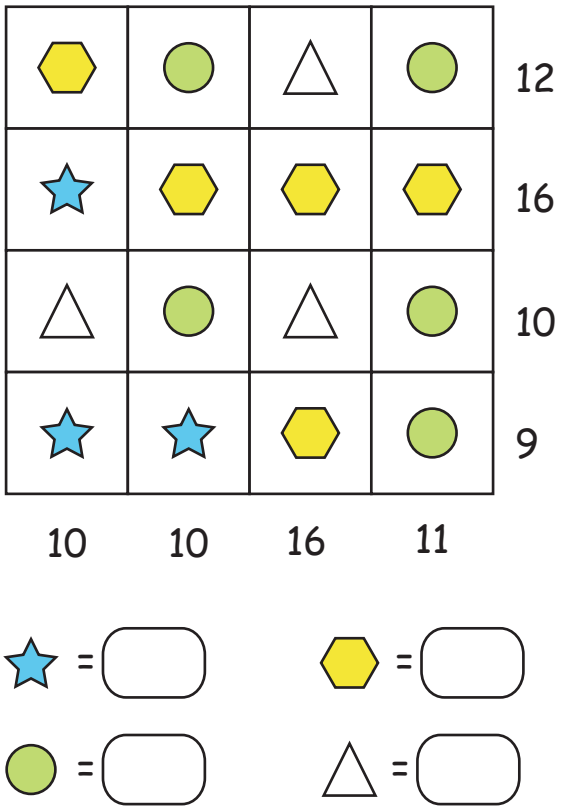

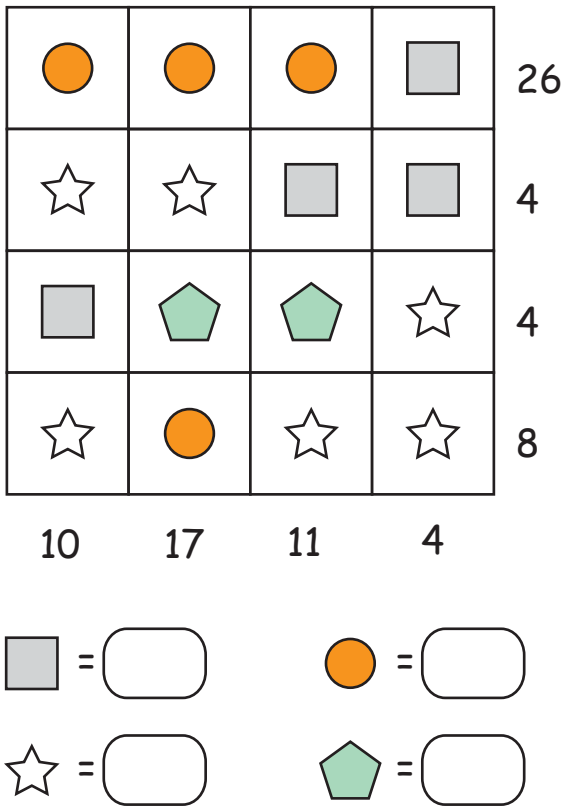

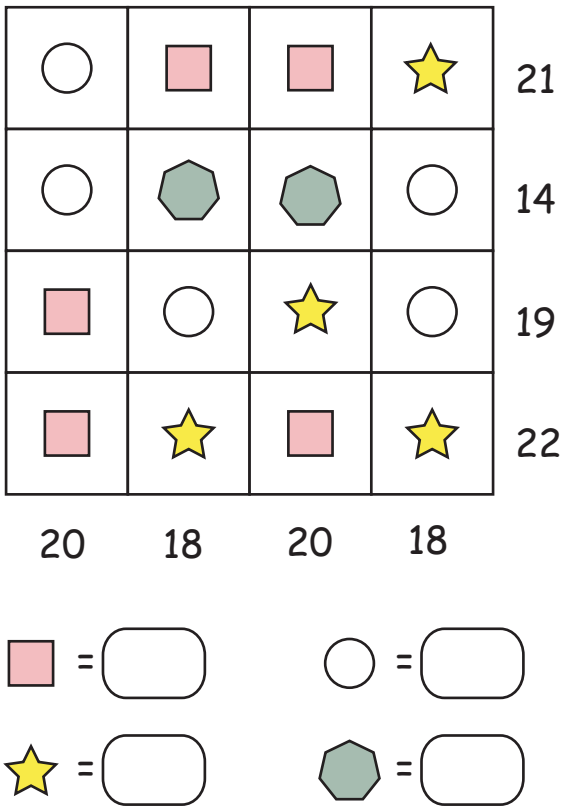

Given the sums of each row and column, find the value of the shapes.

copyright: www.mathinenglish.com

Answers

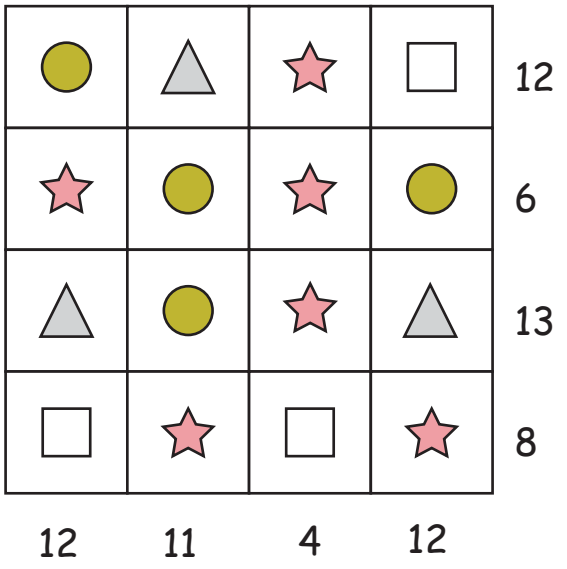

Given the sums of each row and column, find the value of the shapes.

= 3 = 0

= 5 = 4

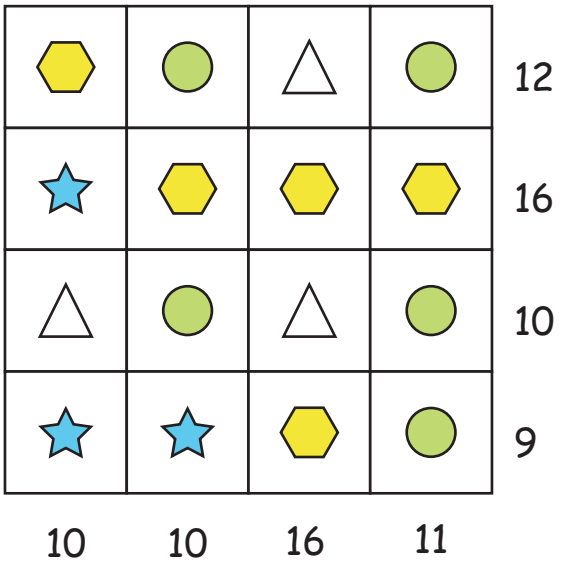

= 1 = 5

= 2 = 3

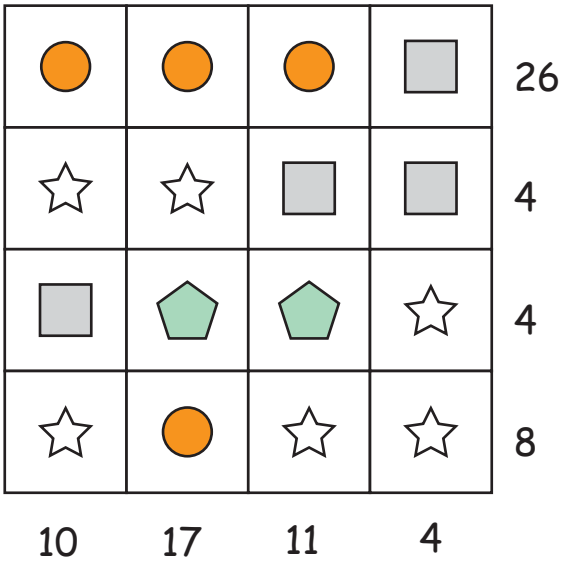

= 2 = 8

= 0 = 1

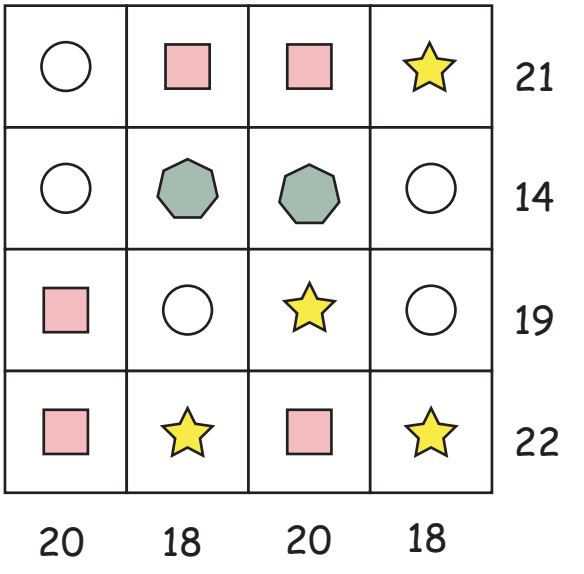

= 6 = 4

= 5 = 3

copyright: www.mathinenglish.com