Multiplication Shape Algebra

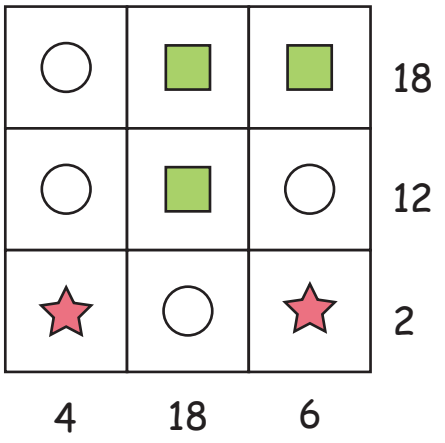

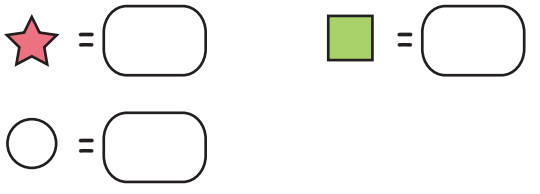

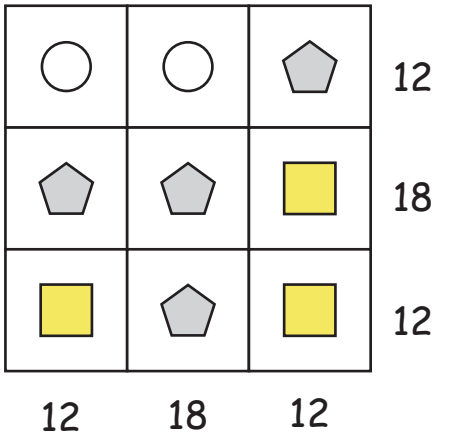

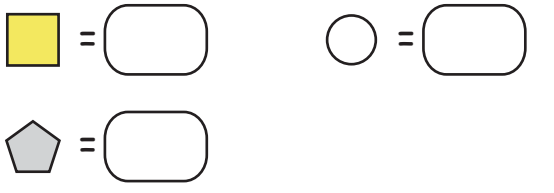

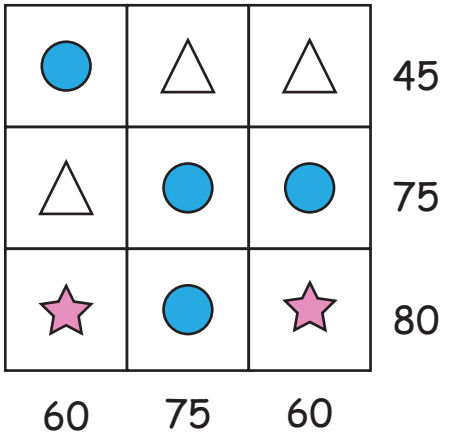

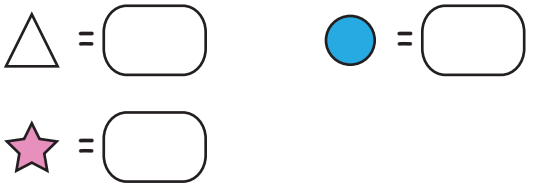

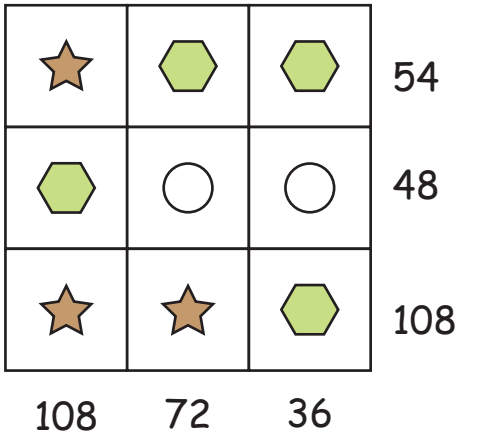

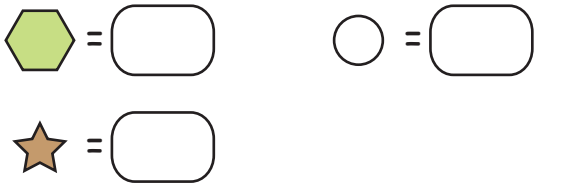

Given the products of the shapes in each row and column, find the value of them.

copyright: www.mathinenglish.com

Answers

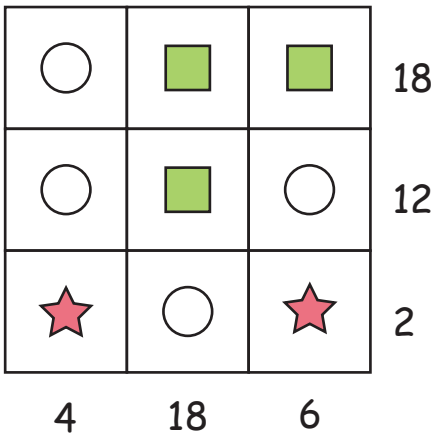

Given the products of the shapes in each row and column, find the value of them.

★ = 1 ■ = 3

○ = 2

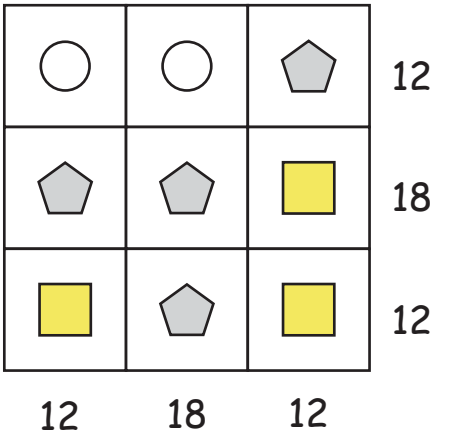

■ = 2 ○ = 2

⬟ = 3

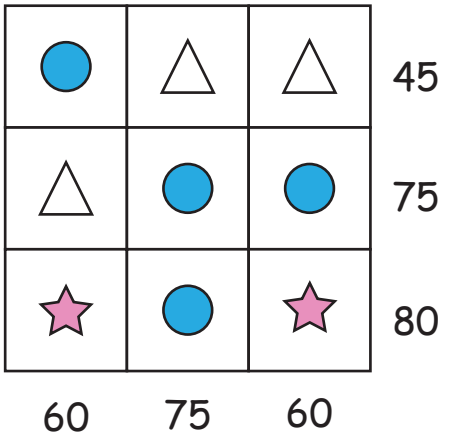

△ = 3 ● = 5

★ = 4

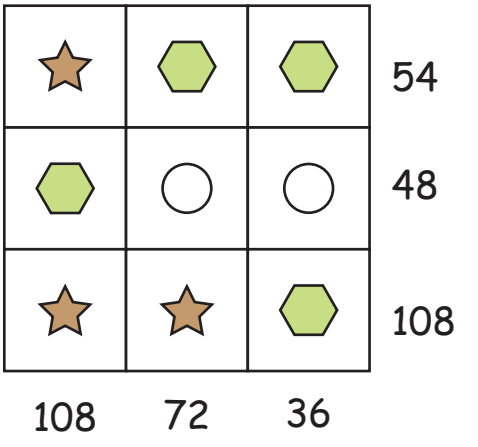

⬢ = 3 ○ = 4

★ = 6

copyright: www.mathinenglish.com